Thank you for downloading!

Thank you so much for downloading this printable! I hope you find it helpful!

These printables are for personal or classroom use only. That means you cannot copy, reproduce, or change any content from the download, except for your own personal, non-commercial use.

- You may **not** redistribute the contents of my downloads in whole or in part, for any reason.
- Please do not link directly to the PDF online or share this on Dropbox or another shared website.

Make sure to use the most current version of Adobe Reader to avoid any printing problems.
If you have any questions, please email me at angela@teachingmama.org

-Angela

Name: _____

COUNTING 1-10

Directions: Count the objects and color the correct answer.

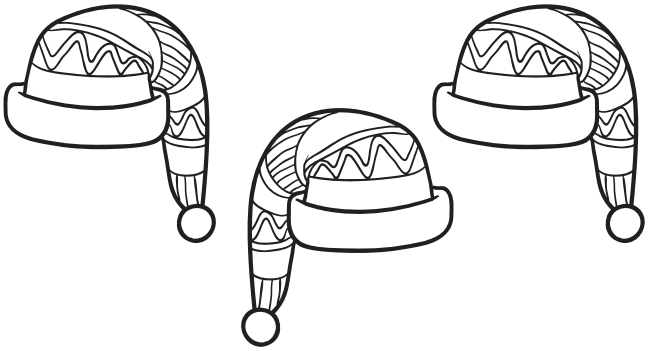

4 3 2

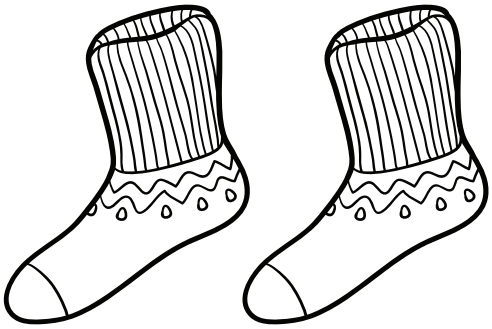

1 3 2

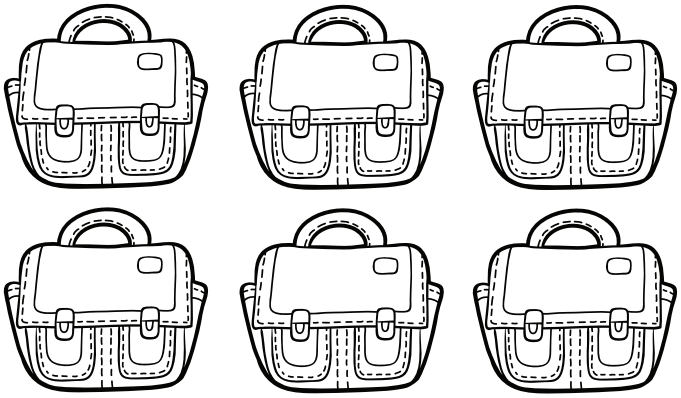

6 7 5

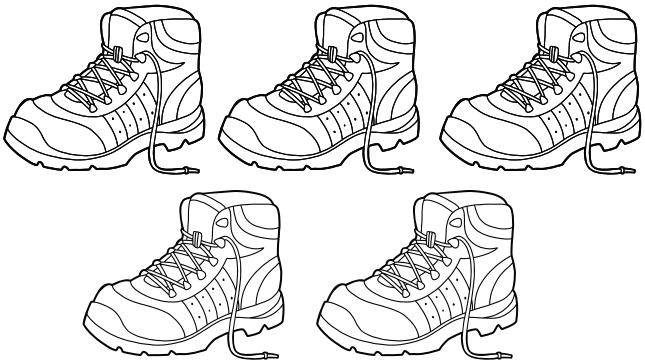

4 5 3

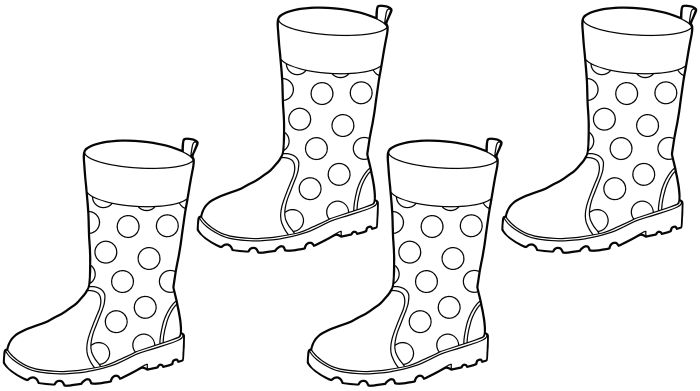

3 4 6

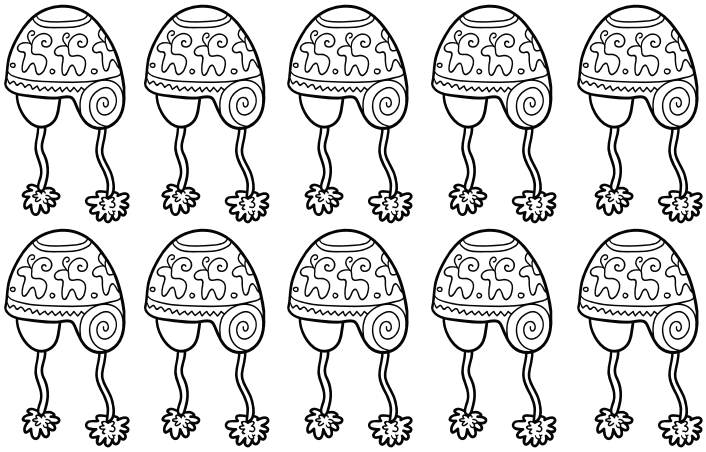

8 10 9

Name: _____

ADDITION 1-10

Directions: Add all items in each box together. Write the equation below.

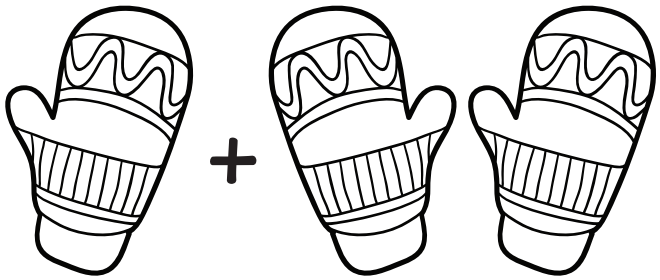

☐ + ☐ = ☐

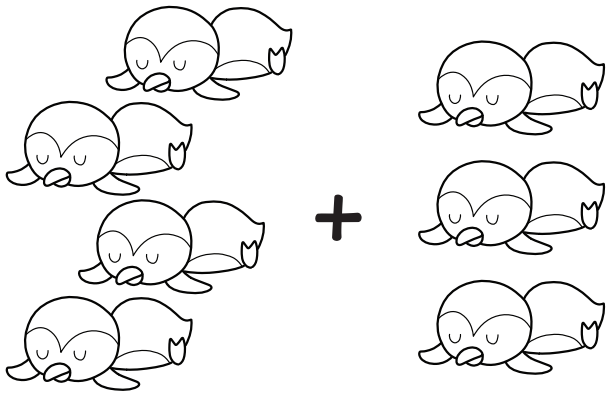

☐ + ☐ = ☐

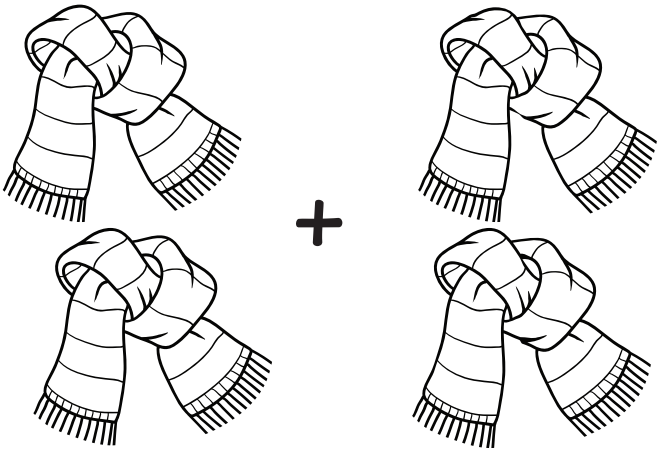

☐ + ☐ = ☐

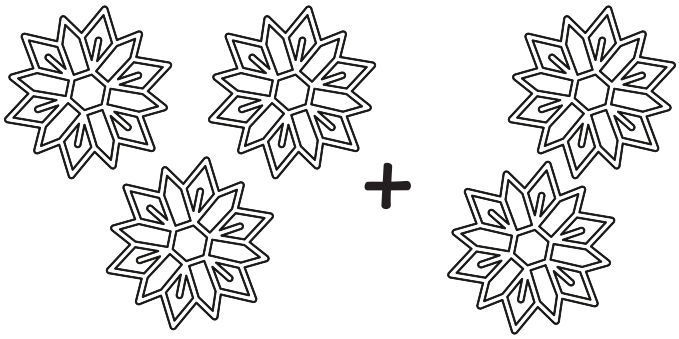

☐ + ☐ = ☐

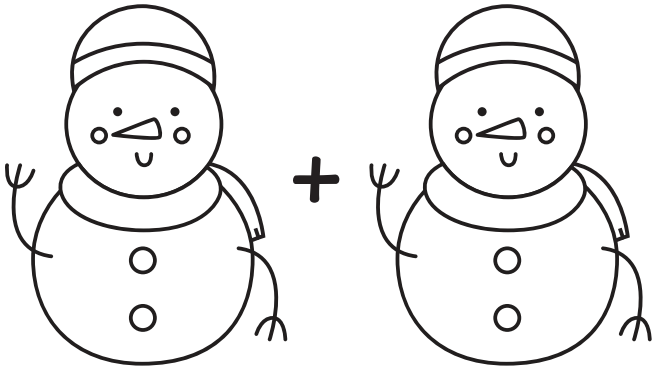

☐ + ☐ = ☐

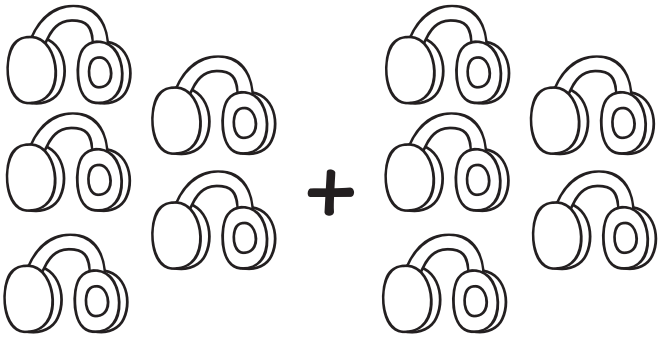

☐ + ☐ = ☐

Name: _____

LET'S MAKE 10

Directions: Draw more mittens to make 10. Fill in the missing number in the equation.

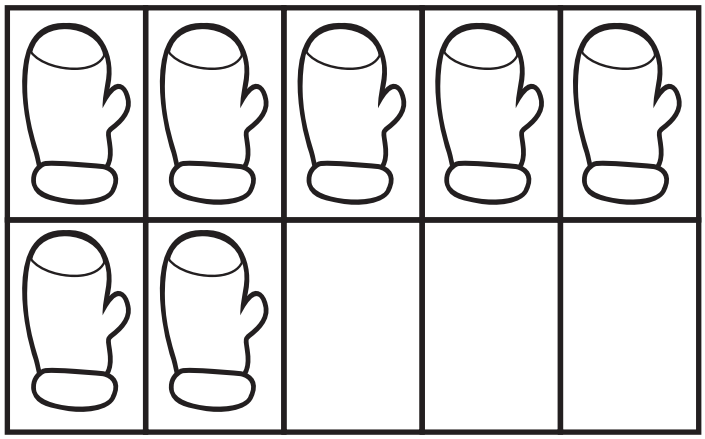

7 + ☐ = 10

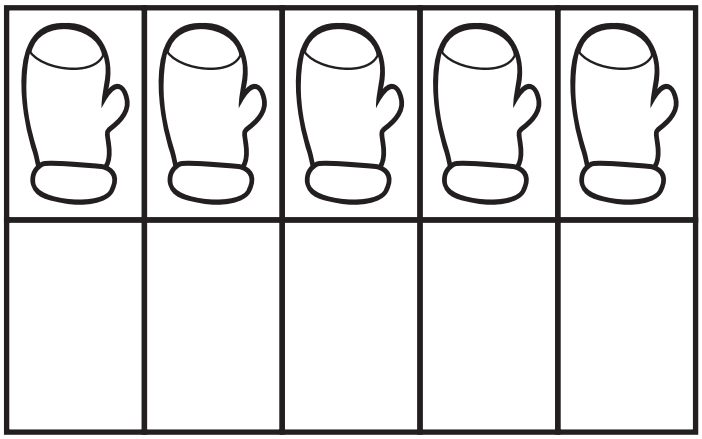

5 + ☐ = 10

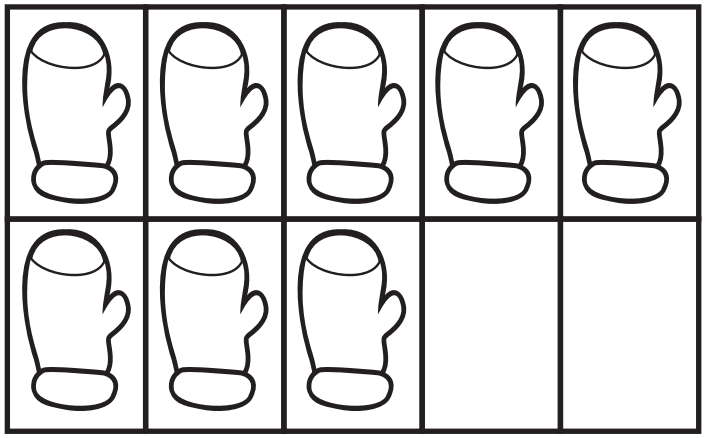

8 + ☐ = 10

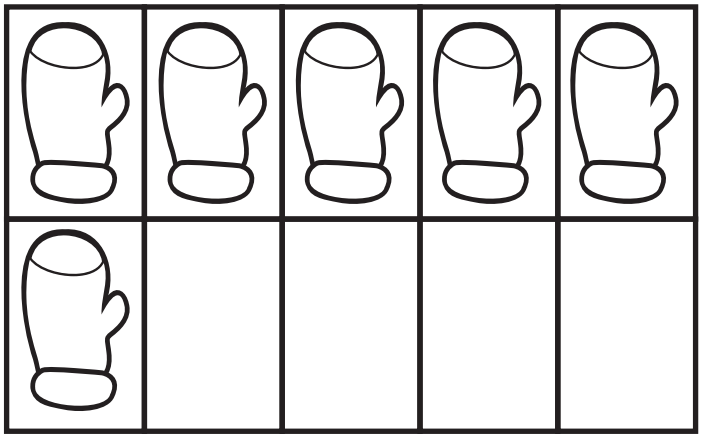

6 + ☐ = 10

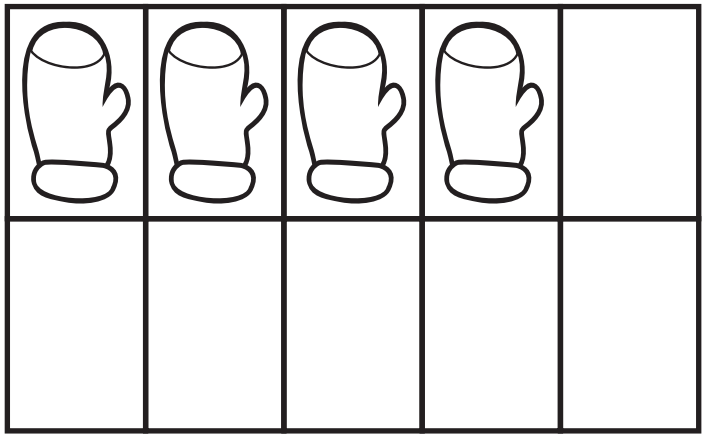

4 + ☐ = 10

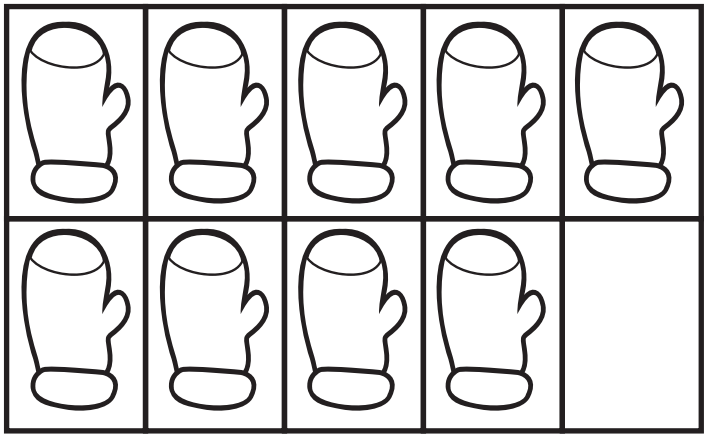

9 + ☐ = 10

Name: _____

NUMBER ORDER 1-10

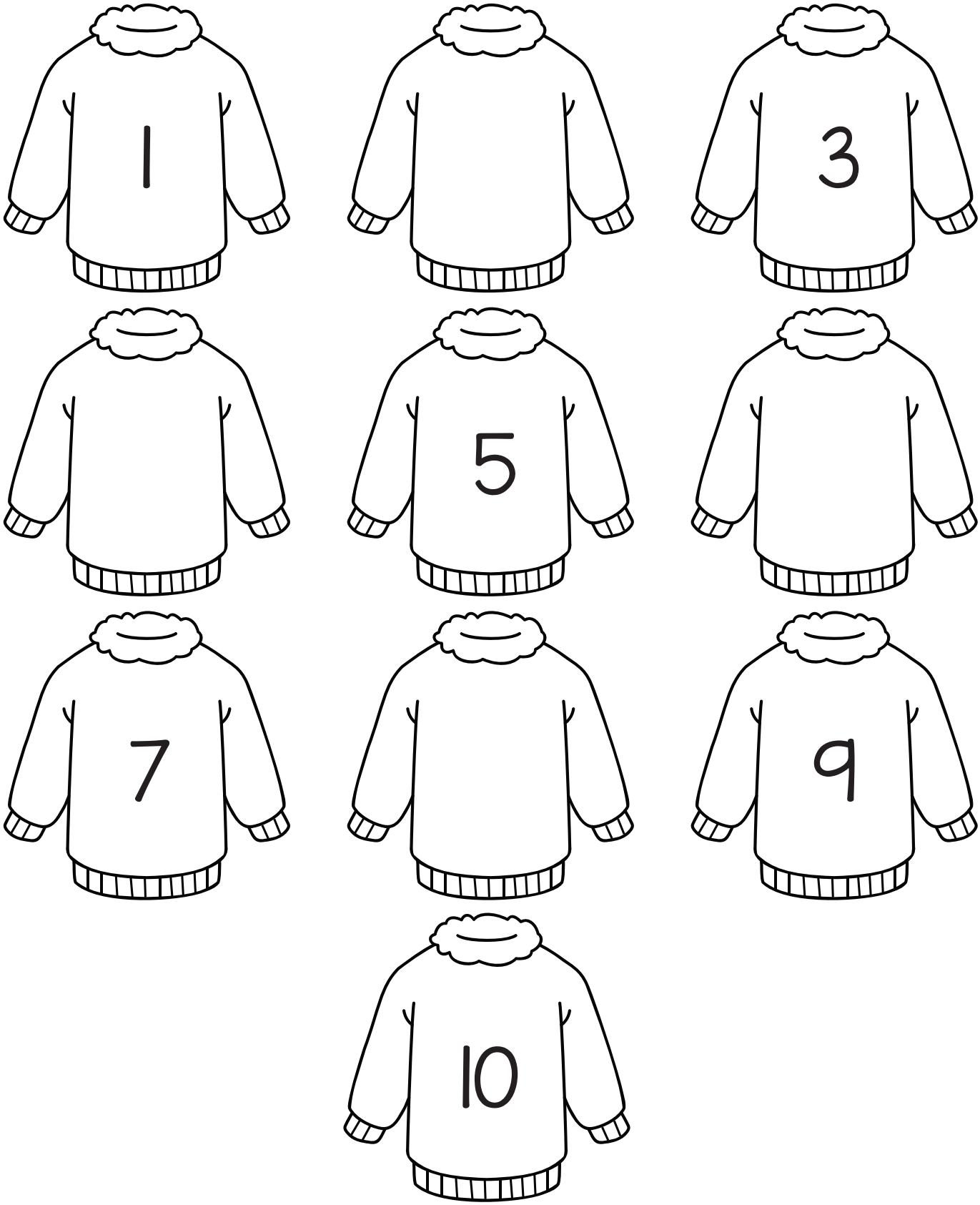

Directions: Fill in the missing numbers.

Name: _____

COLOR BY NUMBER

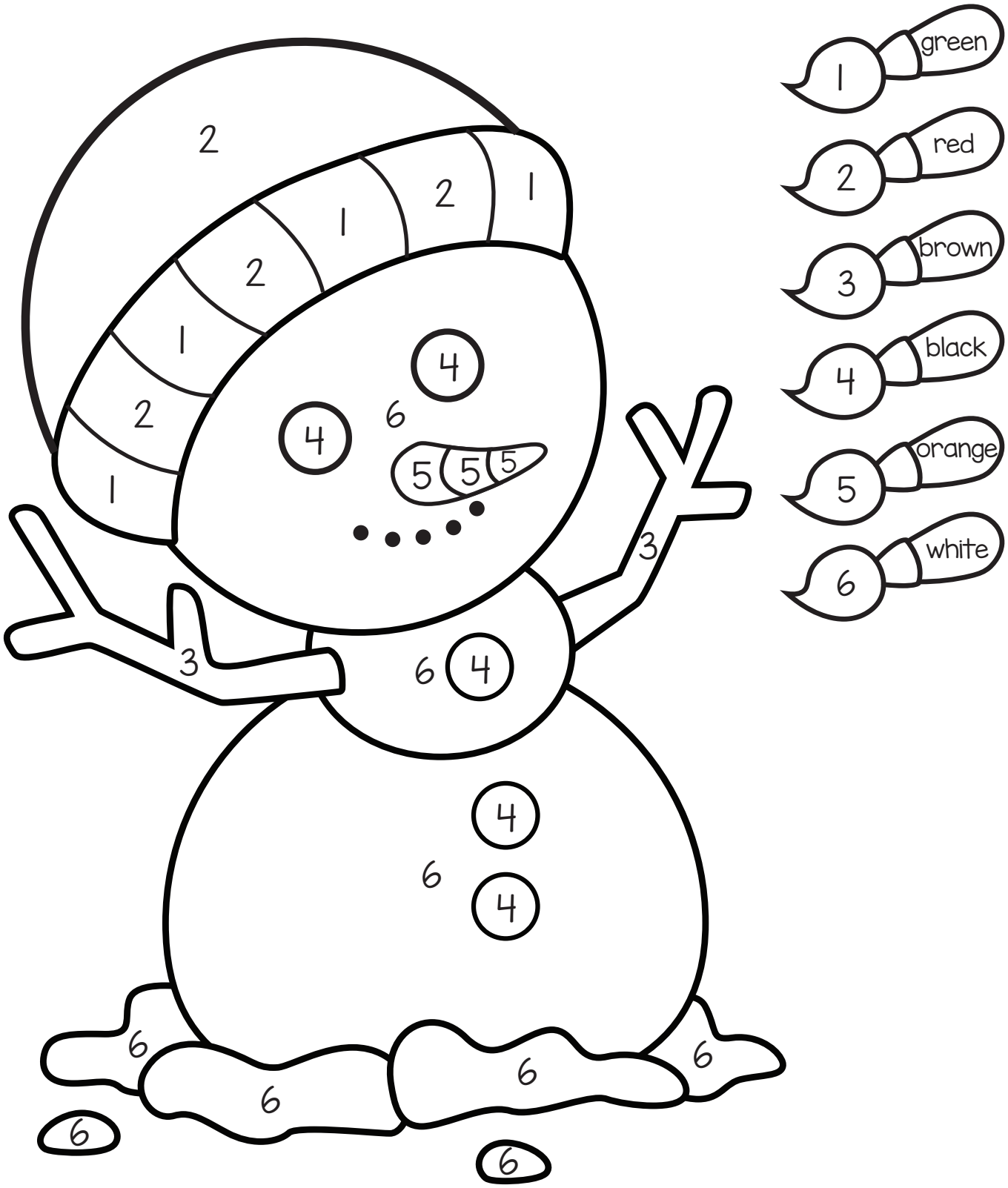

Directions: Color the picture according to the code.

Name: _____

SUBTRACTION 1-10

Directions: Count and cross out the pictures you need to subtract. How many are left?.

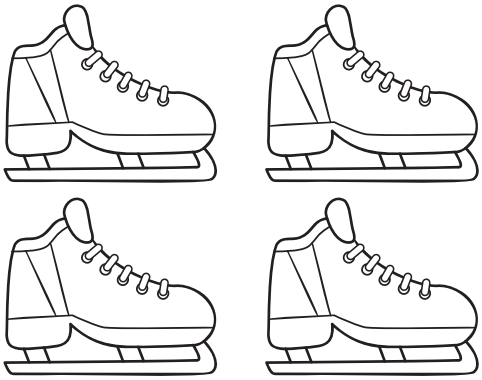

4 - 2 = ☐

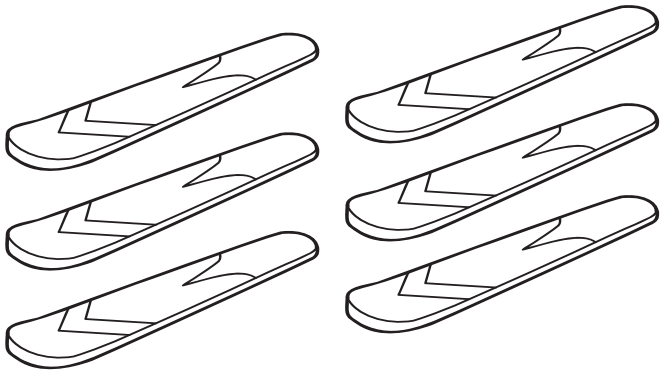

6 - 4 = ☐

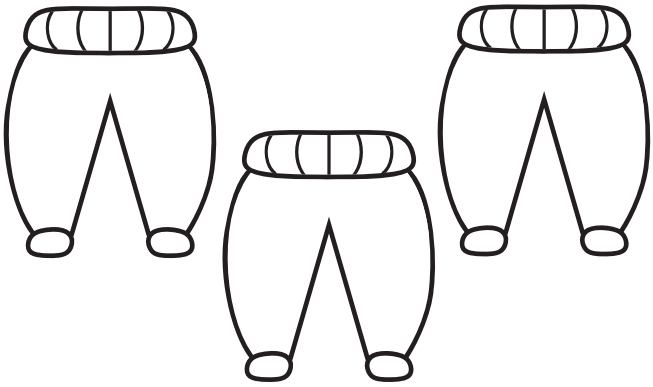

3 - 1 = ☐

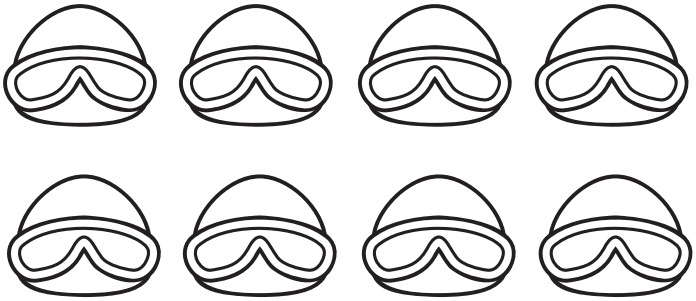

8 - 3 = ☐

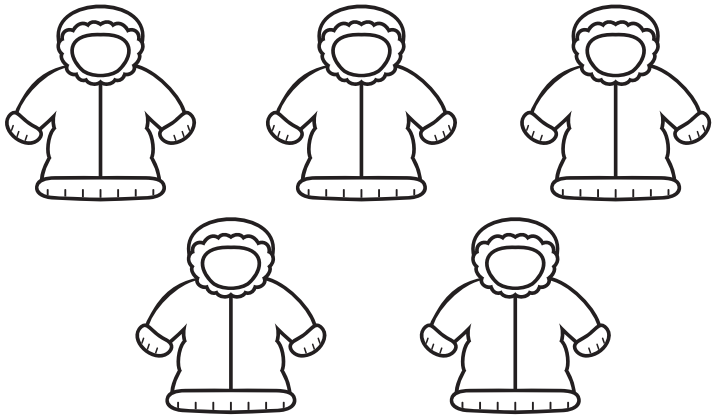

5 - 3 = ☐

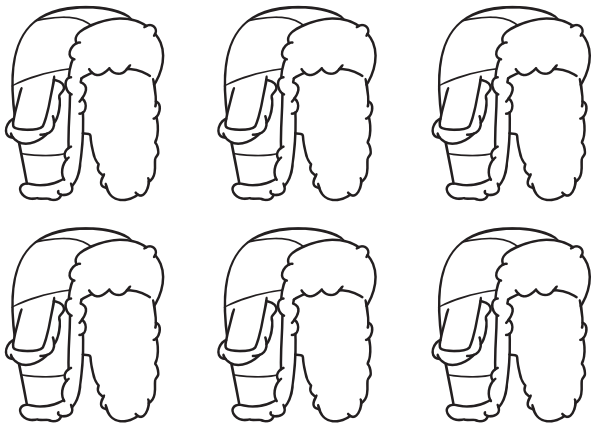

6 - 2 = ☐

Name: _____

NUMBER WORDS

Directions: Count the cocoa in each box. Write the number word on the line.

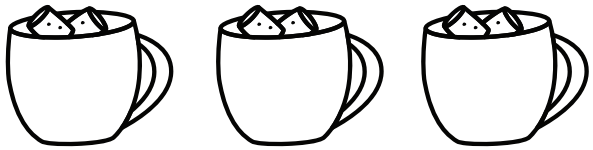

_____

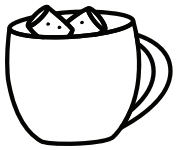

_____

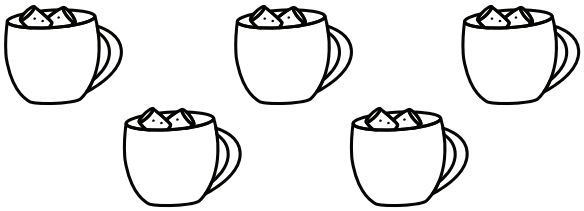

_____

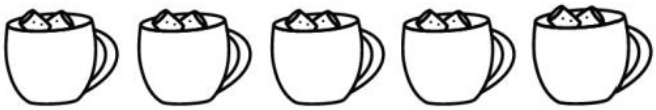

_____

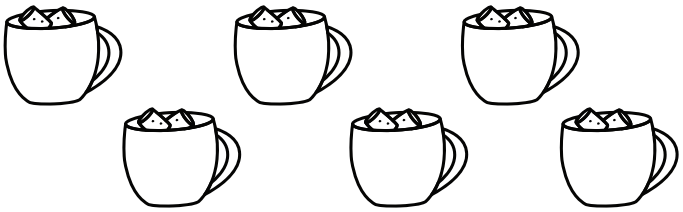

_____

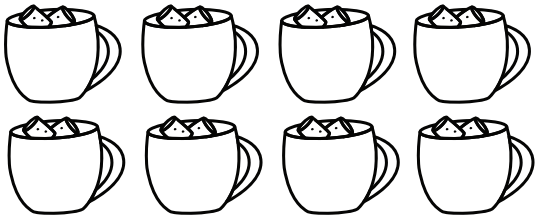

_____

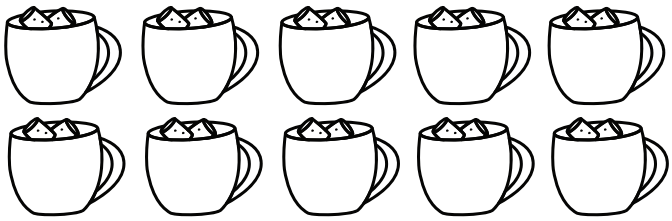

_____

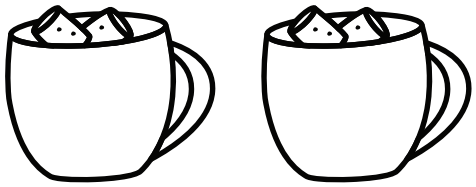

_____

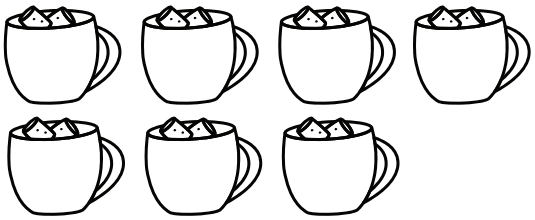

_____

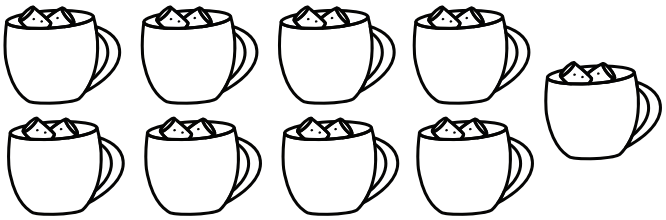

_____

Name: _____

LARGER NUMBERS

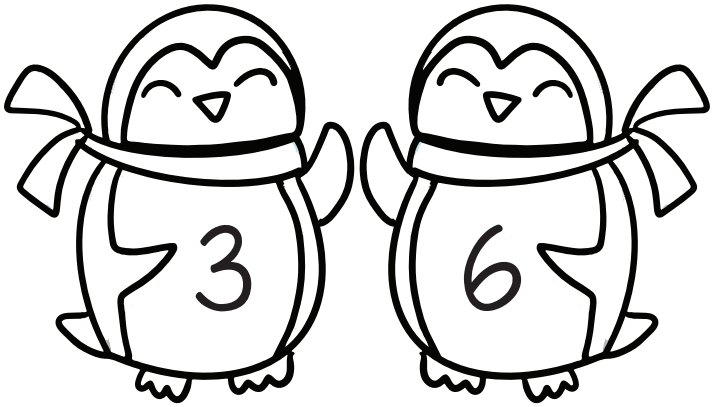

Directions: Color the item with the larger number.

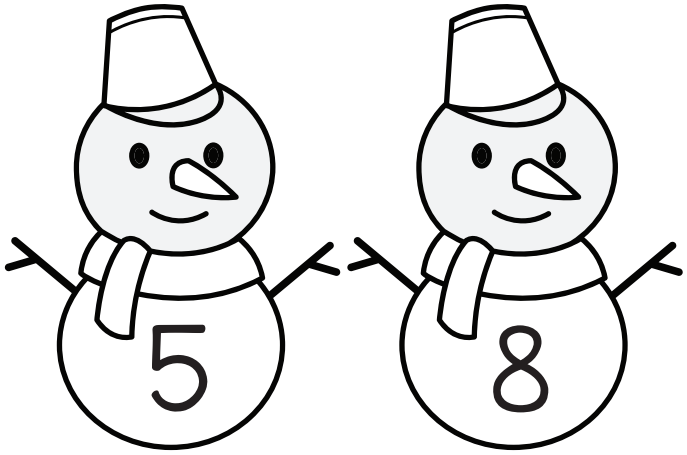

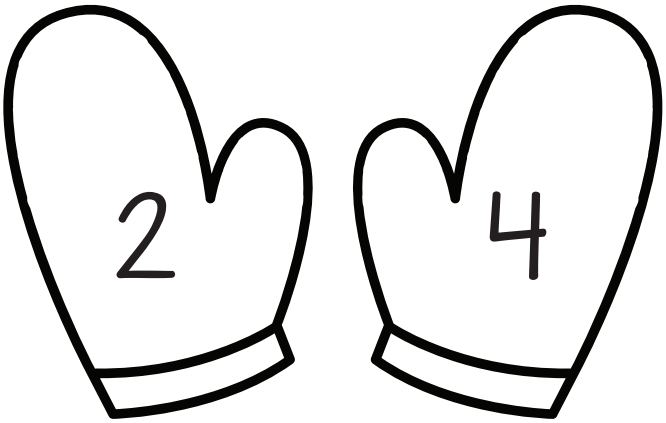

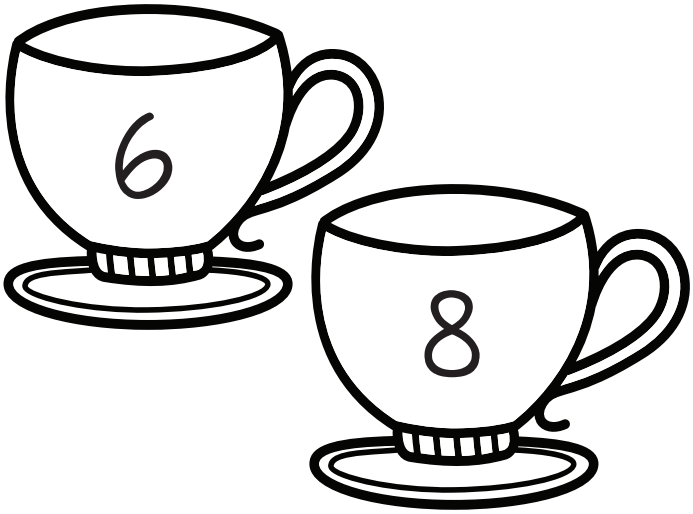

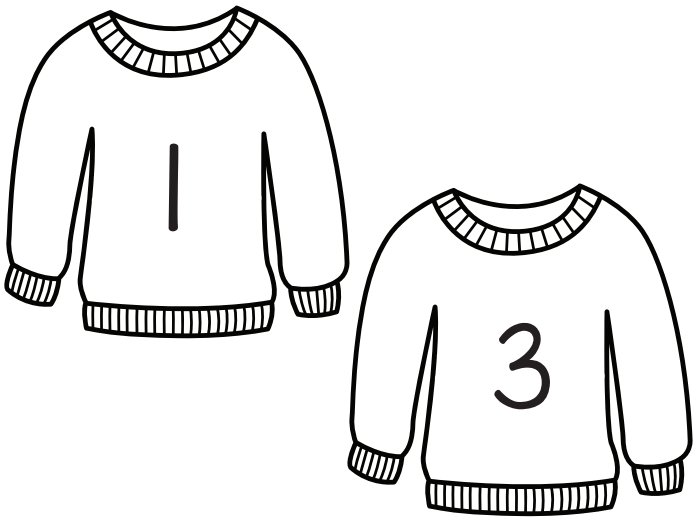

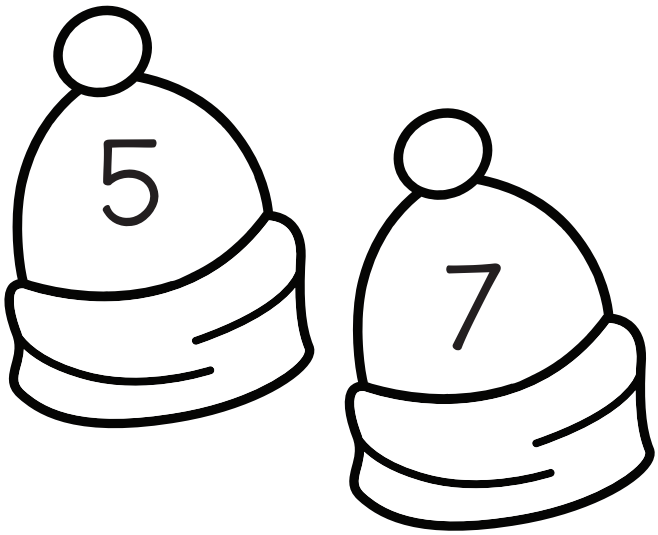